Physics 227 – First Midterm Exam
Tuesday, February 20, 2018

Physics 227, Section

RUID:

Code: 000

Your name with **exam code**

Your signature _____

Turn off and put away ALL electronic devices NOW. NO cell phones, NO smart watches, NO calculators.

1.

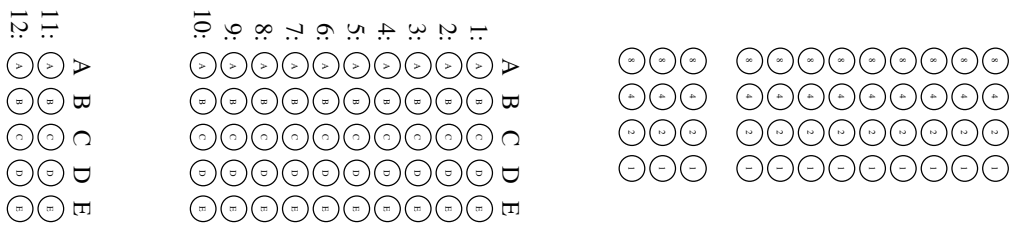

The exam will last from 5:15 to 6:10 PM.
   Use a # 2 pencil to make entries in the circles at the bottom of the cover sheet.
2. Make sure your name and RU ID are correct on the cover page. **CAREFULLY detach the cover sheet (with your name, ID and the answer circless.**
3. During the exam, you may use pencils, NO calculator. and **ONE** $8\frac{1}{2}'' \times 11''$ sheet of paper with handwritten (both sides) equations and notes.
4. There are 12 multiple-choice questions on the exam. For each question, mark only ONE and only one answer on the answer sheet. There is no subtraction of points for an incorrect answer, so even if you cannot work out the answer to a question, you should make an educated guess.

No marks except filled in answer circles below the line, please.

5. Before starting the exam, make sure that your copy contains all 12 questions and the information pages. Bring your exam to the proctor if this is not the case.
6. At the end of the exam, hand in **only the cover sheet**. Retain the question sheets for future reference and study.
7. During the exam, you are allowed one handwritten sheet of paper, 8.5 x 11 inches in size, handwritten on both sides. NO Calculators. NO Cell phones. NO smart watches.
8. The exam consists of 12 multiple-choice questions. For each multiple-choice question mark only **ONE** answer. There is no deduction of points for an incorrect answer, so even if you cannot work out the answer to a question, you should make an educated guess.
9. If you have questions or problems during the exam, you may raise your hand and a proctor will assist you. We will provide the value of physical constants that are needed. It is your responsibility to know the relevant equations.
10. You are not allowed to help any other student, ask for help from anyone but a proctor, change your seat without permission from a proctor or use any electronic device. Doing so will result in a zero score for the exam.
11. **When you are done with the exam, show your student ID to a proctor, hand in only the cover sheet.**

Possibly useful constants:

$\epsilon_0 = 1/\mu_0 c^2 = 8.85 \times 10^{-12}$ C^2/N·m^2

$k = 1/4\pi\epsilon_0 = 8.99 \times 10^9$ N·m^2/C^2

c = speed of light = 3.00×10^8 m/s

$-q_{electron} = q_{proton} = 1.602 \times 10^{-19}$ C

$m_{electron}$ = electron mass = 9.11×10^{-31} kg

m_{proton} = proton mass = 1.67×10^{-27} kg

1 eV = 1.602×10^{-19} J

Circumference of a circle $=2\pi r$; area of a circle is πr^2

Surface area of a sphere $= 4\pi r^2$; Volume of a sphere $= \frac{4}{3}\pi r^3$

Surface area of a cylinder $= 2\pi rh + 2\pi r^2$; Volume of cylinder $= \pi r^2 h$

$\sin(0°) = \cos(90°) = 0$

$\sin(90°) = \cos(0°) = 1$

$\sin(30°) = \cos(60°) = 1/2$

$\sin(60°) = \cos(30°) = \sqrt{3}/2$

$\sin(45°) = \cos(45°) = \sqrt{2}/2$

$\frac{dx^n}{dx} = nx^{n-1}$

$\int x^n = \frac{1}{n+1}x^{n+1}$ except when $n = -1$. For $n = -1$, $\int dx/x = \ln x$

Some metric prefixes:

f = femto = 10^{-15}

p = pico = 10^{-12}

n = nano = 10^{-9}

μ = micro = 10^{-6}

m = milli = 10^{-3}

k = kilo = 10^3

M = mega = 10^6

G = giga = 10^9

1.

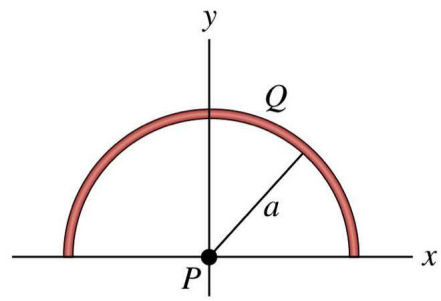

Positive charge is uniformly distributed around a semicircle in the Figure. Which statement is correct for the electric field $\vec{E}$ that this charge produces at the center of curvature (point P)?

a) $\vec{E}$ is in the $+x$-direction.
b) $\vec{E}$ is in the $-x$-direction.
c) $\vec{E}$ is in the $+y$-direction.
d) $\vec{E}$ is in the $-y$-direction.
e) $\vec{E}$ is out of the plane of the paper.

2. Consider an empty hollow spherical conductor with inner radius r and outer radius R. There is a charge Q on the conductor. Which of the following statements is FALSE?

a) There is a surface charge density of $Q/4\pi R^2$ on the outer surface of the sphere.
b) The electric field inside the cavity is $kQ/r^2\,\hat{r}$.
c) The potential inside the cavity is constant.
d) The potential inside the conductor is constant.
e) The charge density inside the cavity is zero.

3. A tiny object carrying a charge of $q_1 = 60\ \mu$C and a second tiny charged object with charge q_2 are initially very far apart. It takes 30 J of work to bring them to a final configuration where q_1 is at $(x_1 = 1, y_1 = 1)$ in mm and q_2 is at $(x_2 = 1, y_2 = 3)$ in mm (Cartesian coordinate system). What is the magnitude of the charge q_2? Assume $k = 1/4\pi\epsilon_0 \approx 10 \times 10^9$ N·m^2/C^2.

a) $q_2 = 0.1\ \mu$C
b) $q_2 = 1.0\ \mu$C
c) $q_2 = 0.5\ \mu$C
d) $q_2 = 0.05\ \mu$C
e) $q_2 = 2.0\ \mu$C

4. When two point charges are separated by a distance d_1, the electric force that each one feels from the other has magnitude F_1. In order to make this force twice as strong, the distance d_2 between the two charges would have to be changed to

a) $d_2 = 2d_1$
b) $d_2 = \sqrt{2}d_1$
c) $d_2 = d_1/\sqrt{2}$
d) $d_2 = d_1/2$
e) $d_2 = d_1/4$

5. An infinitely long non-conducting (insulating) cylinder of radius R carries a uniform volume charge density of ρ. What is the electric field E at a distance $r = R/2$ from the axis of the cylinder?

a) $E = \rho/\epsilon_0$
b) None of the other options is correct because need to know length of the cylinder.
c) $E = \rho R/(4\epsilon_0)$
d) $E = \rho R/(6\epsilon_0)$
e) $E = \rho/(4\pi\epsilon_0 R^2)$

6. Capacitors A and B have capacitances of 2 μF and 4 μF, respectively. They are connected in series to a 300 V battery. What will be the charges Q_A and Q_B on capacitors A and B, respectively?

a) Q_A=600 μC and Q_B=1000 μC
b) Q_A=400 μC and Q_B=400 μC
c) Q_A=2400 μC and Q_B=2400 μC
d) Q_A=1000 μC and Q_B=600 μC
e) Q_A=225 μC and Q_B=225 μC

7. An initially-stationary electric dipole of dipole moment

$$\vec{p} = (5 \times 10^{-10})\ \hat{\imath}\ \text{C-m}$$

is placed in an electric field

$$\vec{E} = (5 \times 10^6)\ \hat{\imath} + (2 \times 10^6)\ \hat{\jmath}\ \text{N/C}.$$

What is the magnitude of the maximum torque τ that the electric field exerts on the dipole?

a) $\tau = 1 \times 10^{-3}$ N·m
b) $\tau = 0$ N·m
c) $\tau = 2 \times 10^{-3}$ N·m
d) $\tau = 2.5 \times 10^{-3}$ N·m
e) $\tau = \sqrt{29} \times 10^{-4}$ N·m

8. Two identical large parallel sheets carry equal but opposite charges. When they are $d_1 = 2.00$ cm apart, the potential difference between them is $V_1 = 20.0$ V. If they are now moved closer until they are $d_2 = 1.00$ cm apart, what is the new potential difference V_2?

a) $V_2 = 5.00$ V
b) $V_2 = 20.0$ V
c) $V_2 = 40.0$ V
d) $V_2 = 80.0$ V
e) $V_2 = 10.0$ V

9. A dielectric-filled parallel-plate capacitor has plate area A, plate separation d and dielectric constant K. The capacitor is connected to a battery that creates a constant voltage V. The dielectric plate is now slowly pulled out of the capacitor, which remains connected to the battery. What is the energy U stored in the capacitor at the moment when the capacitor is half-filled with the dielectric?

a) $U = K\epsilon_0 AV^2/d$
b) $U = (K+1)\epsilon_0 AV^2/4d$
c) $U = (K+1)\epsilon_0 AV^2/2d$
d) $U = K\epsilon_0 AV^2/4d$
e) $U = K\epsilon_0 AV^2/d$

10.

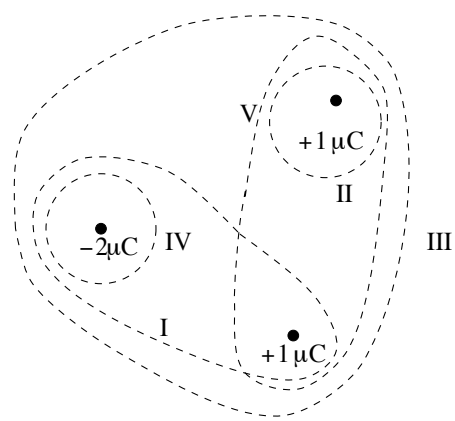

The curves in the figure represent closed Gaussian surfaces that surround different parts of the charge configuration. The flux across each surface i is denoted Φ_i. Rank the flux values across these surfaces.

a) $\Phi_I > \Phi_{II} > \Phi_{III} > \Phi_{IV} > \Phi_V$

b) $\Phi_V > \Phi_{II} = \Phi_I > \Phi_{III} > \Phi_{IV}$

c) $\Phi_I = \Phi_{II} > \Phi_{III} = \Phi_{IV} > \Phi_V$

d) $\Phi_V = \Phi_{IV} > \Phi_{II} = \Phi_I > \Phi_{III}$

e) $\Phi_V > \Phi_{II} > \Phi_{III} > \Phi_I > \Phi_{IV}$

11.

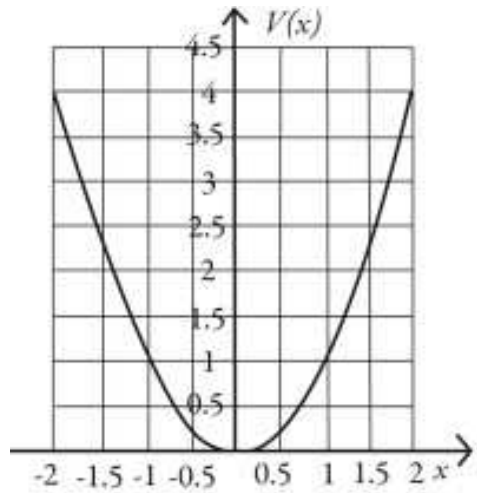

The graph in the figure shows the variation of the electric potential $V(x)$ as a function of the position x. Which of the following correctly describes the orientation of the x component of the electric field E_x along the x axis?

a) E_x is negative from $x = -2$ to $x = +2$.
b) E_x is positive from $x = -2$ to $x = +2$.
c) E_x is negative from $x = -2$ to $x = 0$ and E_x is positive from $x = 0$ to $x = +2$.
d) E_x is positive from $x = -2$ to $x = 0$ and E_x is negative from $x = 0$ to $x = +2$.
e) E_x is zero for all values of x.

12.

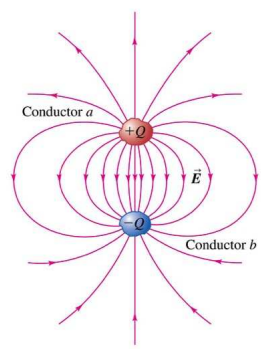

In the figure, the two conductors a and b are insulated from each other, forming a capacitor. You increase the charge on a to $+3Q$ and increase the charge on b to $-3Q$, while keeping the conductors in the same positions. As a result of this change, which of the following statements describes the capacitance C of the two conductors?

a) The capacitance C is 9 times as great.
b) The capacitance C is 6 times as great.
c) The capacitance C remains the same.
d) The capacitance C is 1/3 as great.
e) The capacitance C is 1/9 as great.